8

Revised Edition

DOLPHIN

UNNAL MUDIYUM

SCIENCE

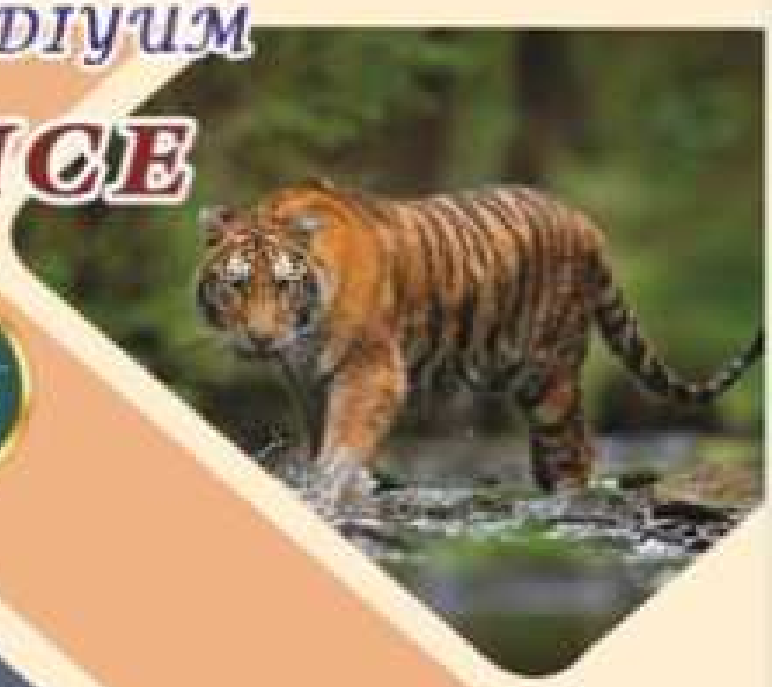

100/100 Sure

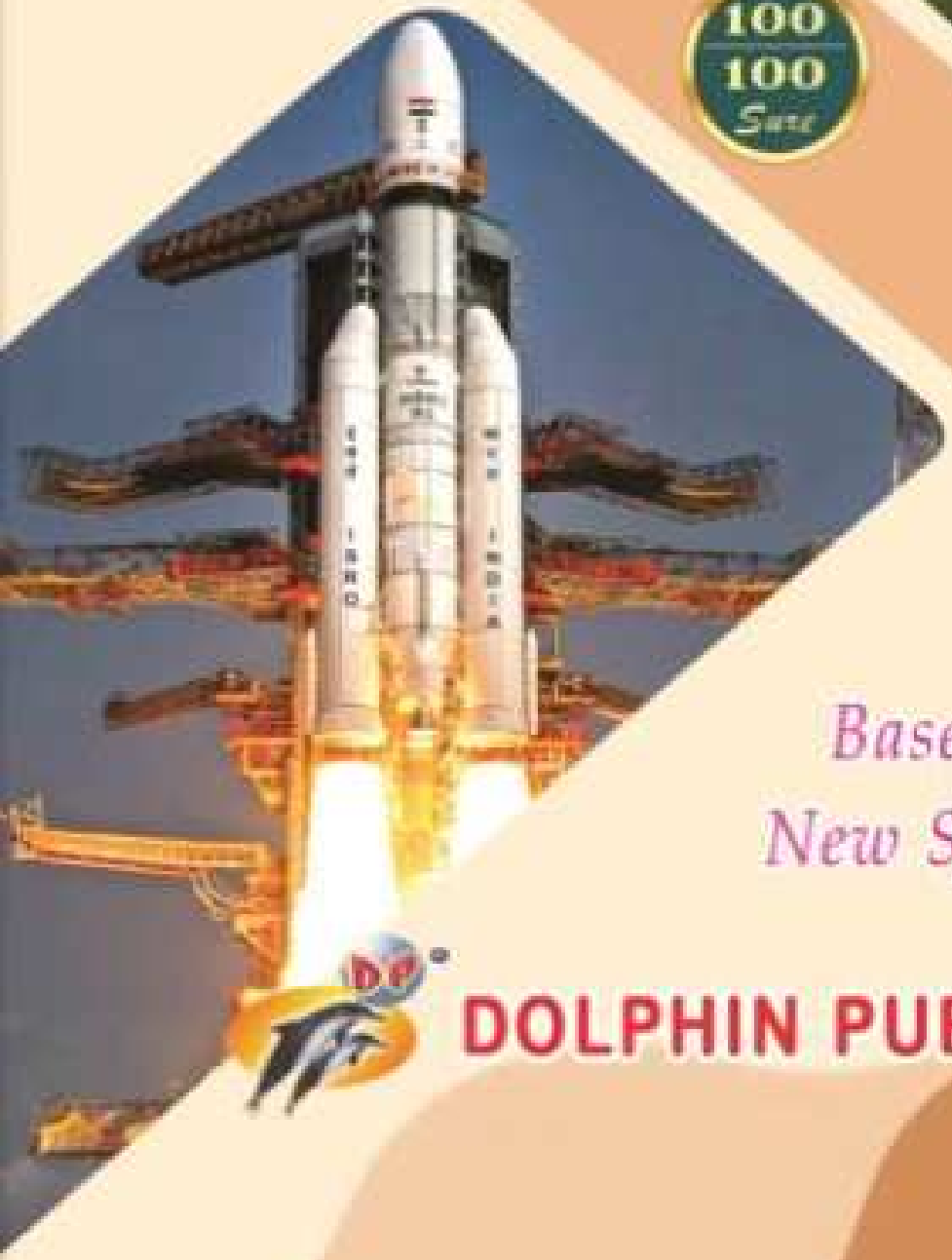

Based On New Syllabus

DOLPHIN PUBLICATIONS

ஆர்டர்களுக்கு மாவட்ட வாரியாக எங்கள் நிர்வாக எண்களை தொடர்பு கொள்ளவும்.

அரியலூர் செங்கல்பட்டு சென்னை கோயம்புத்தூர் கடலூர் தர்மபுரி திண்டுக்கல் ஈரோடு	98653 06197
கள்ளக்குறிச்சி காஞ்சிபுரம் கரூர் கிருஷ்ணகிரி மதுரை மயிலாடுதுறை நாகப்பட்டினம் கன்னியாகுமரி	89256 77710
நாமக்கல் பெரம்பலூர் புதுக்கோட்டை	99435 67646
இராமநாதபுரம் ராணிப்பேட்டை சேலம் சிவகங்கை தென்காசி	99435 67646
தஞ்சாவூர் தேனி திருவள்ளூர் திருவாரூர் தூத்துக்குடி திருச்சி திருநெல்வேலி	93453 14146
திருப்பத்தூர் திருப்பூர் திருவண்ணாமலை நீலகிரி வேலூர் விழுப்புரம் விருதுநகர்	93453 30937

எங்களது ஒரே நிறுவனம் டால்பின் பப்ளிகேசன்ஸ் மட்டுமே. எங்களுக்கு வேறு இணை நிறுவனங்கள் எதுவும் கிடையாது என்பதை அன்புடன் தெரிவித்துக்கொள்கிறோம்.

8 DOLPHIN®

UNNAL MUDIYUM

SCIENCE

Revised Edition

SALIENT FEATURES

1. Choose the following
2. Fill in the blanks
3. Match the following
4. Assertion and Reasoning
5. Answer very briefly
6. Answer briefly
7. Answer in detail
8. Numerical problems
9. Higher Order Thinking Questions

98653 06197 | 89256 77710 | 99435 67646

DOLPHIN PUBLICATIONS®

239, Keelappatti Street, SRIVILLIPUTTUR - 626 125. Virudhunagar Dt. TN.

Mail us : dolphin.pub2005@gmail.com | Visit us : www.kalvidolphin.com

© All Copyrights reserved

Price : Rs. 153

PREFACE

"Science is a beautiful gift to humanity;
We should not distort it". - A.P.J.Abdul Kalam

Welcome to a journey through the realms of Science, where curiosity knows no bounds and knowledge knows no limits. In the other words of A.P.J.Abdul Kalam, **"Dream, dream, dream. Dreams transform into thoughts, and thoughts result in action."** With each turn of the page. We invite you to dream, to question, and to explore the wonders of the universe. All of us do not have equal talent, But, all of us have an equal opportunity to develop our talents. This guide is your platform to nurture your talents, expand your horizons, and make your mark on the world of Science.

This guide will help you to begin the journey with open minds, eager hearts, and the unwavering belief that as Kalam said, **"You have to dream before your dreams can come true."**

Best Wishes From

The Publisher

TO ORDER BOOKS

Respected Head of the Institutions and Teachers,

Thank you for your support to Dolphin Publications.

You are the reason for our grand success.

Now you can order your needed copies by sending the same in your school letter pad.

For order please

Mobile No : 9865306197 / 8925677710 / 9943567646

Whatsapp No : 9345314146

Sms : 9345330937

Website : www.kalvidolphin.com

E-mail ID : dolphin.pub2005@gmail.com

BANK DETAILS (FOR DIRECT DEPOSIT)

D.D. / Cheque :

Should be drawn in favour of 'Dolphin Publications' payable at Srivilliputtur.

ACCOUNT DETAILS

ICICI BANK	CITY UNION BANK
A/C No : 446005500030	A/C No : 328109000204092
IFSC CODE : ICIC0004460	IFSC CODE : CIUB0000328
BRANCH : Srivilliputtur	BRANCH : Srivilliputtur
TAMILNADU MERCANTILE BANK	**KARUR VYSYA BANK**
A/C No : 328150310875103	A/C No : 1804135000006000
IFSC CODE : TMBL0000328	IFSC CODE : KVBL0001804
BRANCH : Srivilliputtur	BRANCH : Srivilliputtur

ICICI Bank iMobile BHIM pockets

Merchant Name : DOLPHIN PUBLICATIONS
Mobile Number : 8668163362

Steps to Pay UPI QR Code
Open UPI app > Select 'Tap to Pay' > Scan QR Code > Enter Amount

G Pay

94427 17794
63743 17883

✷ பணம் / G-PAY செலுத்திய பின் கீழ்க்கண்ட தொலைபேசி எண்களில் தகவல் தெரிவிக்கவும்

98653 06197, 89256 77710, 99435 67646

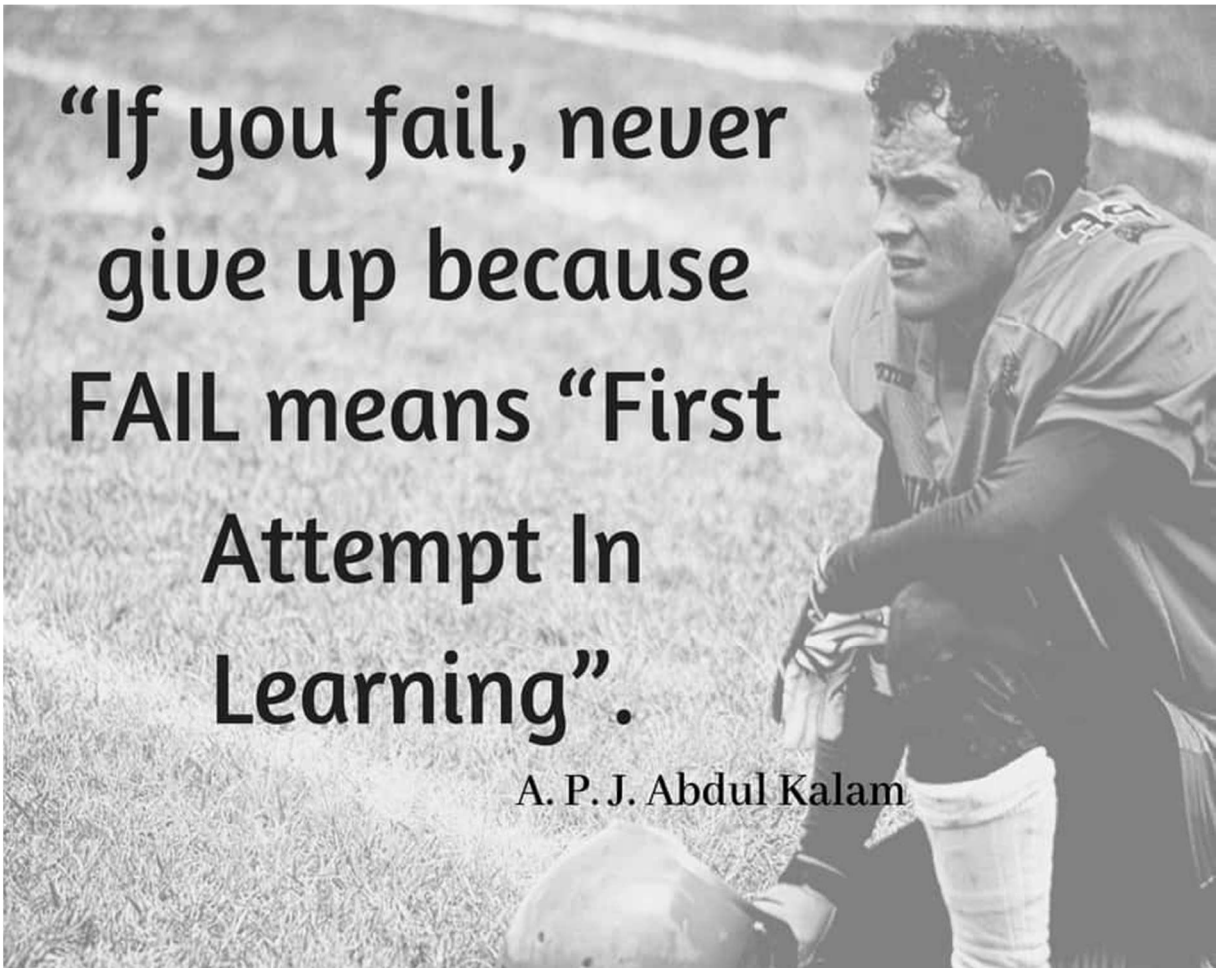
"If you fail, never give up because FAIL means "First Attempt In Learning".
A. P. J. Abdul Kalam

Table Of Contents

Unit	Title	Page No.	Month
1	Measurement	1	June
2	Force and Pressure	8	July
3	Light	16	August
4	Heat	22	September
5	Electricity	28	October
6	Sound	37	November
7	Magnetism	44	January
8	Universe and Space Science	49	February
9	Matter Around Us	54	June
10	Changes Around Us	59	July
11	Air	67	August
12	Atomic Structure	71	October

Unit	Title	Page No.	Month
13	Water	76	November
14	Acids And Bases	83	December
15	Chemistry In Everyday Life	88	January
16	Microorganisms	93	June
17	Plant Kingdom	99	July
18	Organisation of Life	105	August
19	Movements in Animals	112	October
20	Reaching the Age of Adolescence	120	November
21	Crop production and Management	127	January
22	Conservation of Plants and Animals	132	February
23	Libre office calc	138	February
	Question Bank	140	

UNIT 1

MEASUREMENT

Learning Objectives

After the completion of this lesson, students will be able to:

- understand fundamental quantities and units.
- explain the system of units and measurements.
- analyse the different system of units.
- know about temperature, amount of substance, electric current and luminous intensity.
- explore the knowledge of accuracy in measurements.
- differentiate plane angle and solid angle.
- solve problems related to measurement.

A6K2E

EXERCISE

Page No: 9

I. CHOOSE THE BEST ANSWER

1. Which one of the following systems of unit is the British System of unit?

a) CGS b) MKS c) FPS d) SI **[c) FPS]**

2. Electric current is a _____ quantity

a) base b) supplementary c) derived d) professional **[a) base]**

3. SI unit of temperature is _____.

a) celsius b) fahrenheit c) kelvin d) ampere **[c) kelvin]**

4. Luminous intensity is the intensity of _____

a) laser light b) UV light c) visible light d) IR light **[c) visible light]**

5. Closeness of two or more measured values is called as _____

a) accuracy b) precision c) error d) approximation

[b) precision]

6. Which one of the following statement is wrong?

a) Approximation gives a accurate value.

b) Approximation simplifies the calculation.

c) Approximation is very useful when little information is available.

d) Approximation gives the nearest value only **[a) Approximation gives a accurate value]**

II. FILL IN THE BLANKS

1. The solid angle is measured in _____ **[Steradian (Sr)]**
2. The coldness or hotness of a substance is expressed by _____ **[Temperature]**
3. _____ is used to measure electric current **[Ammeter]**
4. One mole of a substance contains _____ atoms molecules **[$6.023 \times 10^{+23}$]**
5. The uncertainty in measurement is called as _____ **[Errors]**
6. The closeness of the measured value to the original value is _____ **[Accuracy]**
7. The intersection of two straight lines gives us _____ **[Plane angle]**

III. STATE TRUE OR FALSE. IF FALSE, CORRECT THE STATEMENT

1. Temperature is a measure of **total kinetic energy** of the particles in a system. **[False, Average kinetic energy]**
2. If one coulomb of charge is flowing in one **minute**, it is called 'ampere' **[False, second]**
3. Amount of substance gives the number of particles present in a substance. **[True]**
4. Intensity of light coming from a candle is approximately equal to one 'candela'. **[True]**
5. **Quartz clocks** are used in GPS Devices **[False, Atomic clock]**
6. Angle formed at the top of a cone is an example for **'plane angle'.** **[False, Solid angle]**
7. The number 4.582 can be rounded off as 4.58 **[True]**

IV. MATCH THE FOLLOWING

			Answer
1.	Temperature	Closeness to the Actual Value	**Measure of hotness or coldness**
2.	Plane angle	Measure of hotness or coldness	**Angle formed by the intersection of two planes**
3.	Solid angle	Closeness to two or more measurements	**Angle formed by the intersection of three or more planes**
4.	Accuracy	Angle formed by the intersection of three or more planes	**Closeness to the Actual Value**
5.	Precision	Angle formed by the intersection of two planes	**Closeness to two or more measurements**

V. CONSIDER THE STATEMENT GIVEN BELOW AND CHOOSE THE CORRECT OPTION

a) Both assertion and reason are true and reason is the correct explanation of the assertion.

b) Both assertion and reason are true but reason is not the correct explanation of the assertion.

c) Assertion is true, but reason is false.

d) Both assertion and reason are false.

1. **Assertion** : The SI system of units is the suitable system for measurements.
   Reason : The SI unit of temperature is kelvin.

[b) Both assertion and reason are true but reason is not the correct explanation of the assertion.]

---

2. **Assertion** : Electric current, amount of substance, luminous intensity are the fundamental physical quantities.
   Reason : They are independent of each other.

[b) Both assertion and reason are true but reason is not the correct explanation of the assertion.]

---

3. **Assertion** : Radian is the unit of solid angle.
   Reason : One radian is the angle subtended at the centre of a circle by an arc of length equal to its radius.

[*Assertion is false, but reason is true.]

VI. ANSWER VERY BRIEFLY

1. How many base quantities are included in SI system?

- There are seven base quantities are included in SI system.

---

2. Give the name of the instrument used for the measurement of temperature.

- Thermometers are used to measure the temperature.

---

3. What is the SI unit of luminous intensity?

- The SI unit of luminous intensity is candela.

---

4. What type of oscillations are used in atomic clocks?

- Periodic vibrations are used in atomic clocks.

---

5. Mention the types of clocks based on their display.

1. Analog clocks
2. Digital clocks

---

6. How many times will the 'minute hand' rotate in one hour?

- The 'minute hand' will rotate 60 times in one hour.

---

7. How many hours are there in a minute?

- There are 0.0167 hours in a minute.

VII. ANSWER BRIEFLY

1. What is measurement?

- The process of finding an unknown physical quantity by using a standard quantity is called as measurement.

2. Name the three scales of temperature?

The three scales of temperature are

i) Celsius

ii) Fahrenheit

iii) Kelvin

3. Define - Ampere.

- If one coulomb of charge is flowing through a conductor in one second, then the amount of current flowing is said to be one ampere.

4. What is electric current?

- The amount of electric charges flowing through a conductor in one second is called as the magnitude of electric current.

$$\text{Electric current} = \frac{Amount\ of\ electric\ charge}{time}$$

$$I = \frac{Q}{t}$$

5. What do you mean by luminous intensity?

- The measure of the power of the emitted light by a light source in a particular direction, per unit solid angle is called as luminous intensity.
- The SI unit of luminous intensity is Candela (cd)

6. Define – Mole.

- Mole is defined as the amount of substance, which contains 6.023×10^{23} entities.
- It is denoted as 'mol'.

7. What are the differences between plane angle and solid angle?

Plane angle	Solid angle
It is the angle made at the point of intersection of two lines or planes.	It is the angle by the intersection of three or more planes at a common point.
It is two dimensional	It is three dimensional
Its unit is radian	Its unit is steradian

VIII. ANSWER IN DETAIL

1. List out the base quantities with their units.

S.No.	Quantity	Unit	Symbol
1.	Length	Metre	M
2.	Mass	Kilogram	Kg
3.	Time	Second	S
4.	Temperature	Kelvin	K
5.	Electric current	Ampere	A
6.	Amount of Substance	Mole	Mol
7.	Luminous Intensity	Candela	cd

2. Write a short note on different types of clocks.

Types of clock

- Based on display
  - Analog clocks
  - Digital clocks
- Based on working mechanism
  - Quarts clock
  - Atomic clock

1) Analog clocks:

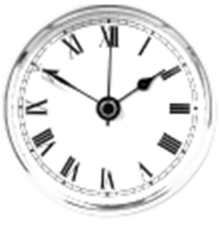

- Analog clocks look like a classic clock.
- It has three hands to show time
  i) Hours hand – It shows hour
  ii) Minutes hand – It shows minute
  iii) Seconds hand – It shows second
- Analog clocks can be driven either mechanically or electronically.

2) Digital clocks:

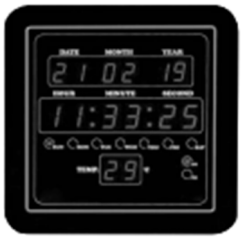

- A digital clock displays the time directly.
- It shows the time in numerals or other symbols.
- It may have 12 hours or 24 hours display
- Recent clocks are showing date, day, month, year, temperature etc.

3) Quartz clock:

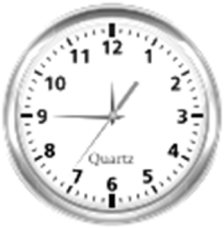

- These clocks are activated by electronic oscillations. Which are controlled by a quartz crystal.

- The frequency of a vibrating crystal is very precise. So it is more accurate than mechanical clock.

4) Atomic clock:

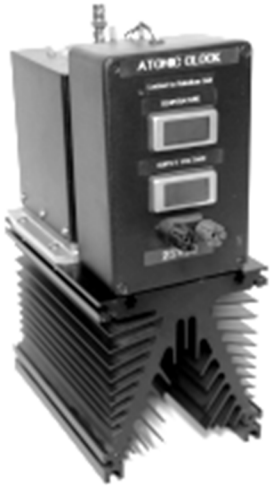

- These clocks make use of periodic vibrations occurring within the atom.
- These clocks have an accuracy of one second in every 10^{13} seconds.
- Atomic clocks are used in Global positioning system (GPS) Global Navigation Satellite System (GLONASS) and International Time distribution services.

IX. HIGHER ORDER THINKING QUESTION

1.

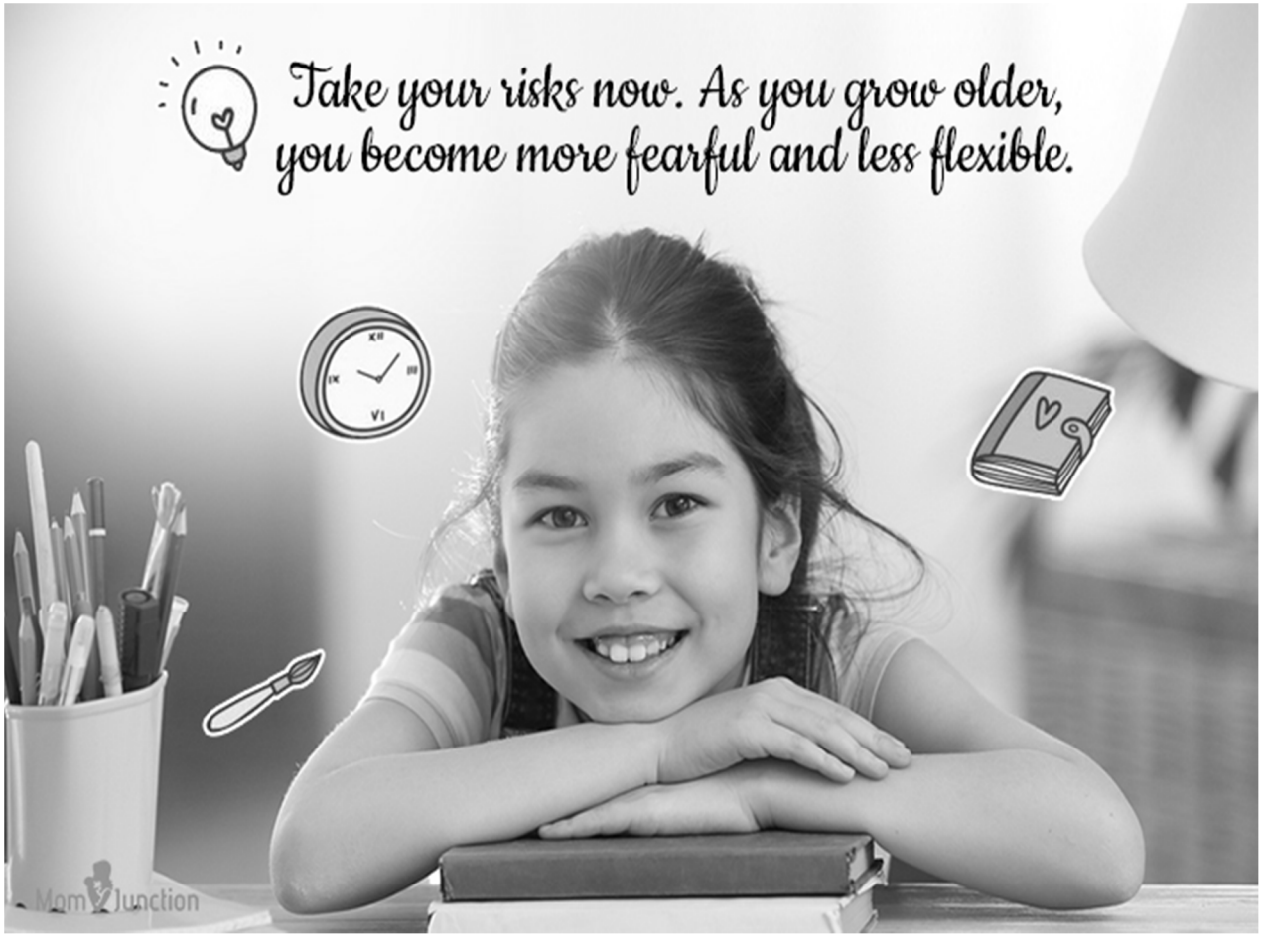

Your friend was absent to school yesterday. You are enquiring about his absence. He told that he had fever and it was measured to be 100°C . Is it possible to have 100°C fever? If he is wrong, try to make him understand.
   - There is no possible to have 100°C fever
   - The average human body temperature is 98.4°F to 98.6°F
   - In celcius scale, it is about 37°C
   - So, I will try to make him understand by saying that, it is possible to have 100°F fever, but it is not possible to have 100°C.

UNIT 9

MATTER AROUND US

Learning Objectives

After the completion of this lesson, students will be able to:

- know about the types of matter.
- know the symbols of various elements.
- classify elements into metals, non-metals and metalloids
- compare the properties of metals and non metals.
- acquire knowledge about compounds of solids, liquids and gases.
- know about the uses of compounds in daily life.

65CWG

EXERCISE

Page No: 101

I. CHOOSE THE BEST ANSWER

1. The liquid metal used in thermometers is

a) copper b) mercury c) silver d) gold **[b) mercury]**

2. The Pictorial symbol for water given by the alchemists was

a) 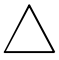 b) 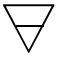 c) 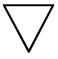 d) 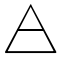 **[c)** 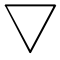 **]**

3. Which one of the following element name is not derived from planet?

a) Plutonium b) Neptunium c) Uranium d) Mercury **[d) Mercury]**

4. Symbol of Mercury is

a) Ag b) Hg c) Au d) Pb **[b) Hg]**

5. A form of non - metal which has high ductility is

a) nitrogen b) oxygen c) chlorine d) carbon **[d) carbon]**

6. The property which allows metals to be hammered into their sheets is _____

a) ductility b) malleability c) conductivity d) shining strength

[b) malleability]

7. The non-metal which conducts electric current is

a) carbon b) oxygen c) aluminium d) sulphur **[a) carbon]**

8. Pencil lead contains

a) graphite b) diamond c) aluminium d) sulphur **[a) graphite]**

9.

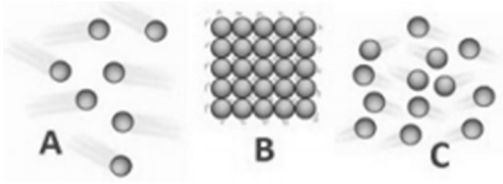

Identify the state of matter based on the arrangement of the molecules.

a) A – Gas, B – Solid, C - Liquid b) A – Liquid, B – Solid, C – Gas

c) A – Gas, B – Solid, C - Liquid d) A – Liquid B – Gas, C - Solid

[a) A – Gas, B – Solid, C - Liquid]

II. FILL IN THE BLANKS

1. The element which possesses the character of both metals and non metals are called ____ **[metailoids]**
2. The symbol of tungsten is _____ **[W]**
3. Melting point of most metal is _____ than non - metal **[higher]**
4. Water contains _____ and _____ element. **[hydrogen, oxygen]**
5. _____ is used as semiconductor **[Silicon (or) germanium]**

III. MATCH THE FOLLOWING

a.

			Answer
1.	Iron	For making wires	**Sewing needle**
2.	Copper	Sewing needle	**For making wires**
3.	Tungsten	As a fuel for ignition in rocket	**Making the filament of a bulb**
4.	Boron	Making the filament of a bulb	**As a fuel for ignition in rocket**

b.

			Answer
1.	Atom	Building block of matter	**Building block of matter**
2.	Element	Atoms of different kinds	**More than one atom**
3.	Compound	More than one atom	**Atoms of different kinds**
4.	Molecule	Smallest unit of a substance	**Smallest unit of a substance**

IV. ANSWER VERY BRIEFLY

1. What is ductility?

- Ductility is a material property that describes its ability to be stretched or drawn into a thin wire or thread without breaking.
- Metals can be drawn into thin wires.
- Example: Copper wires.

---

2. Write the constituent elements and their symbols for the following compounds.

a) Carbon monoxide b)Washing soda.

a) Carbon monoxide

- (CO) – Carbon and oxygen

b) Washing soda

- Na_2CO_3 – Sodium,Carbon and Oxygen.

---

3. Write the symbols for the following elements.

a) Oxygen b) Gold c) Calcium d) Cadmium e) Iron

- Oxygen – O
- Gold – Au
- Calcium – Ca
- Cadmium – Cd
- Iron – Fe

---

4. Which non-metal is essential for our life and all living beings?

- Oxygen is a non-metal.It is essential for our life and all living beings.

---

5. Why are bells made of metals?

- On being hit, metals produce a typical sound. Hence, they are said to be sonorous.
- This property is being made used in making temple bells.

---

6. What does a chemical symbol represent?

- A chemical symbol represents an element in chemistry.
- The symbols of the most common elements, mainly non-metals, use the first letter of their English name.
- E.g. Oxygen - O

---

7. Give two examples for metalloids.

- Boron
- Silicon

---

8. Mention any three compounds that exist in liquid state.

- Water
- Hydrochloric acid
- Nitric acid

---

9. Write three properties of metalloids.

- Metalloids can form alloys with other metals
- Some metalloids, such as silicon and germanium, can act as electrical conductors under the specific conditions, thus they are called semiconductors.
- The physical properties of metalloids tend to be metallic, but their chemical properties tend to non-metallic.

V. ANSWER BRIEFLY

1. Can you store pickle in an aluminium utensil? Give reason.

- No, we cannot store lemon pickle in an aluminium utensil because aluminium is a metal and metals readily react with acids to produce hydrogen. When aluminium comes in contact with lemon, which is acidic, would react to give hydrogen and the pickles will be spoiled.

2. Tabulate the differences between metals and non-metals.

Property	Metal	Non-metal
Physical state at room temperature	Usually solid	Solid, liquid or gas
Malleability	Good	Poor – Usually soft or brittle
Ductility	Good	Poor – usually soft or brittle

3. Why are utensils made up of aluminium and brass?

- The cooking utensils are made up of aluminium and brass because they are good conductors of heat.
- Aluminium will form a layer of protective oxide that prevents further reaction.
- Aluminium is also relatively cheap and that is why it is used widely in making utensils.

4. Define Alchemy.

- In the days of alchemists, different materials that people used were represented by different symbols while they tried to change less valuable metal into gold.
- That process was called alchemy and the men who did this work were known as alchemists.

5. Name the elements with the following symbols.

a) Na b) W c) Ba d) Al e) U

- Na – Sodium
- W – Tungsten
- Ba – Barium
- Al – Aluminium
- U – Uranium.

6. Name six common non-metals and write their symbols.

Non – metals	Symbols
Sulphur	S
Carbon	C
Oxygen	O
Hydrogen	H
Helium	He
Nitrogen	N

7. Mention any four compounds and their uses.

- Water – For drinking and as solvent
- Table salt – Essential component of our daily diet, preservative for meat and fish.
- Slaked lime – White washing of walls
- Lime stone – Preparation of chalk pieces.

8. Name the metals that are used in jewellery

- Silver and gold are used in jewellery.

9. Mention the uses of the following compounds.

a) Baking soda b) Bleaching powder c) Quick lime

- Baking soda – Fire extinguisher, preparation of baking powder and preparation of cakes and bread.
- Bleaching powder – As bleaching agent, disinfectant and sterilisation of drinking water.
- Quick lime – Manufacture of cement and glass.

VI. GIVEN REASON

1. Give reasons for the following.

(a) Aluminum foils are used to wrap food items.
(b) Immersion rods for heating liquids are made up of metallic substances.
(c) Sodium and potassium are stored in kerosene.
(d) Mercury is used in thermometers.

a) Aluminium foils are used to wrap food items.

- Aluminium is malleable, soft and does not react with food items, so it is used to wrap food items.

b) Immersion rods for heating liquids are made up of metallic substances.

- Metals are good conductors of heat and electricity, so immersion rods are made up of metallic substances.

c) Sodium and potassium are stored in kerosene.

- Sodium and potassium tarnish rapidly on exposure to air due to the formation of oxide and then carbonate at the surface. So they are stored in kerosene to protect them from the action of air. Since they react with water, they are not stored in water.

d) Mercury is used in thermometers.

- Mercury is used in thermometers and barometers because of its high density and uniform expansion at different temperature.

2. Why wires cannot be drawn from materials such as stone or wood?

- Wires cannot be drawn from wood or stone. Because wood is bad conductor of electricity and it does not assist the properties which metals have such as malleability

UNIT 16

MICROORGANISMS

Learning Objectives

After the completion of this lesson, students will be able to:

- understand different types of microorganisms.
- differentiate various microorganisms based on their shape and occurrence.
- know the role of microbes in various fields such as medicine, agriculture, industry and daily life.
- know the effects of harmful microorganisms.
- understand the relationship between man and microbes.
- know the effects of prions and virions on human health.

EXERCISE

Page No: 189

I. CHOOSE THE BEST ANSWER

1. Microorganisms are measured in _____
a) cm b) mm c) micron d) meter **[c) micron]**

2. _____ shows both living and nonliving characteristics.
a) Protozoa b) virus c) Bacteria d) Fungi **[b) virus]**

3. _____ is a prokaryotic microorganisms.
a) Virus b) Algae c) Fungi d) Bacteria **[d) Bacteria]**

4. Based on shape, the bacteria are classified into _____ types.
a) two b) three c) four d) five **[c) four]**

5. Common cold in human is caused by _____
a) plasmodium b) influenza c) vibrio cholera d) aphthovirus
[b) influenza]

II. FILL IN THE BLANKS

1. _____ is prepared from a mould called penicillium **[Penicillin]**
2. _____ are the infectious protein particles. **[Prion]**

3. The infecting virus particle found outside the host cell is _____ **[Virion]**
4. Microorganism can be seen with the help of a _____ **[Microscope]**
5. Bacteria, which have a flagellum at one end is classified as _____ **[Monotrichous]**

III. STATE TRUE OR FALSE. IF FALSE, CORRECT THE STATEMENT

1. Disease causing microorganisms are called pathogens. **[True]**
2. Female anopheles mosquito is a carrier of dengue virus. **[False - Malaria (Plasmodium)]**
3. Chicken pox is a communicable disease. **[True]**
4. Citrus canker is transmitted by insects. **[False, air, water]**
5. Yeast is used in the large scale production of alcohol. **[True]**

IV. MATCH THE FOLLOWING

			Answer
1.	Nitrogen fixing bacteria	Vaccine	**Rhizobium**
2.	Tuberculosis	Prion	**Bacteria**
3.	Kuru	Lactobacillus acidophilus	**Prion**
4.	Probiotics	Bacteria	**Lactobacillus acidophilus**
5.	Edward Jenner	Rhizobium	**Vaccine**

V. ANSWER THE FOLLOWING QUESTIONS.

Mark the correct one as:

a. If both assertion and reason are true and reason is the correct explanation of assertion.
b. If both assertion and reason are true and reason is not the correct explanation of assertion.
c. If assertion is true but reason is false.
d. If both assertion and reason are false.

1. **Assertion** : Malaria is caused by Protozoa.
   Reason : The disease if transmitted by mosquito.
   Answer : **a. If both assertion and reason are true and reason is the correct explanation of assertion.**
2. **Assertion** : Algae are heterotrophic.
   Reason : They do not have chlorophyll.
   Answer : **Assertion is false but reason is true.**

VI. ANSWER VERY BRIEFLY

1. **Write the name of any nitrogen fixing bacteria.**
   - Rhizobium bacteria
   - Cyanobacteria
   - Nostoc

2. **Name the bacteria used in the production of vinegar.**
   - Lactobacillus is the bacteria used in the production of vinegar

3. Write the names of any three protozoans.

- Amoeba
- Plasmodium
- Paramecium

4. Who discovered penicillin?

- Alexander Flemming discovered penicillin.

5. Which diseases can be prevented by vaccination?

- Polio
- Smallbox
- Measles
- Mumps
- Rubella
- Tuberculosis

VII. ANSWER BRIEFLY

1. Write the four types of bacteria, based on their shape.

- Bacilli – Rod shaped bacteria.
- Spirilla – Spiral shaped bacteria.
- Cocci – Spherical or ball shaped bacteria.
- Vibrio – Comma shaped bacteria..

2. What are antibiotics?

- Antibiotic is a substance produced by living organisms which is toxic for other organisms.
- Example: Penicillin

3. What are pathogens?

- A few microorganisms are harmful to human, animals and plants. They cause diseases and hence they are called as Pathogens.

4. How disease causing microorganisms enter into human beings?

- Pathogens enter into the body through cuts and wounds in the skin, mouth or nose and cause diseases.

5. Why microorganisms are essential for agriculture?

Natural fertilizer :

- Microorganisms are called as decomposers becuse they act upon degradable wastes

Nitrogen fixation :

- Rhizobium bacteria living in the root nodule of leguminous plants enrich the soil by fixing the atmospheric nitrogen as nitrates which are essential for the growth of plants.

Biocontrol agents :

- Microbes are used to protect crops from pests

VIII. ANSWER IN DETAIL

1.

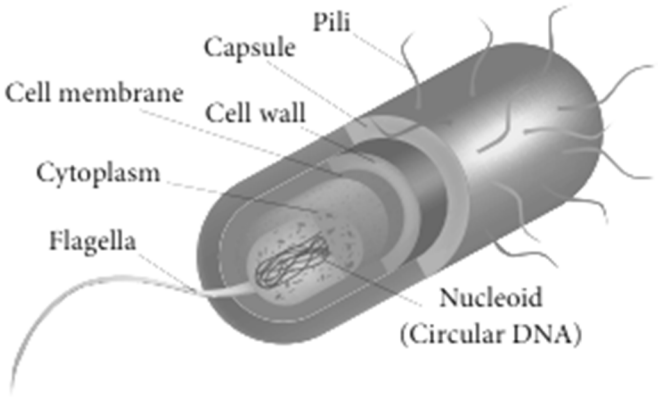

Write a short note on bacteria and its structure.

- Bacteria are single – celled prokaryotes (cells without nuclei).
- Bacteria are grouped under the kingdom Monera. The study of Bacteria is called Bacteriology.
- Bacteria are of two types based on respiration
  1. Aerobic bacteria (requires oxygen).
  2. Anaerobic bacteria (Does not require oxygen).
- A bacterium has an outer covering known as the cell wall. Nuclear material is represented by a nucleoid without nuclear membrane.
- An extra chromosomal DNA called plasmid is present in the cytoplasm.
- Protein synthesis is carried out by 70S ribosomes. Other cell organelles (mitochondria, Golgi body endoplasmic reticulum etc.,) are absent. Flagella aids in locomotion.

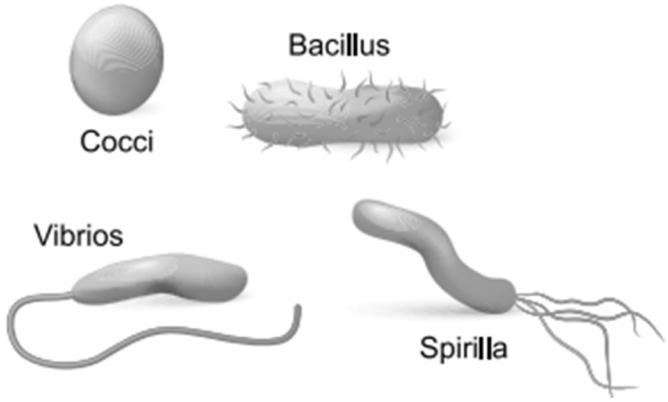

- Bacteria are classified according to the shape of their cells. They are:
- 1.Bacilli
- 2.Spirilla
- 3.Cocci
- 4.Vibrio

1. **Bacilli :**
- Rod shaped bacteria. Eg. Bacillus anthracis

2. **Spirilla :**
- Spiral shaped bacteria. Eg. Helicobacter pylori

3. **Cocci :**
- Spherical or ball shaped bacteria. They can stick together in pairs (diplococcus) or form a chain (streptococcus) or occur in bunches (staphylococcus)

4. **Vibrio :**
- Comma shaped bacteria. Eg. Vibrio cholera

---

2. How microorganisms are useful in the field of medicine?

- We obtain antibiotics and vaccines from microbes.

Antibiotics :

- The word 'anti' means 'against'. Antibiotic is a substance produced by living organisms which is toxic for other organisms.
- Sir Alexander Fleming was the first person to discover the antibiotic penicillin in the year 1928.
- The antibiotic penicillin was obtained from the fungi Penicillium chrysogenum.
- It is used to treat diseases such as tetanus and diphtheria.
- The antibiotics streptomycin is obtained from Streptomyces bacteria to cure various bacterial infections. Eg. Plague.

Vaccines :

- Vaccines are prepared from dead or weakened microbes.
- Edward Jenner was the first person to discover small pox vaccine.
- He coined the term vaccination. When the vaccine is injected to the body of a patient, the body produces antibodies to fight against the germs.
- These antibodies remain inside the body and protect from future invasion of the germs.
- Therefore, vaccination is otherwise called as immunization. Eg: MMR
- Vaccine is given for preventing Measles, Mumps and Rubella.
- BCG (Bacille Calmette Guerin) vaccine is given for preventing Tuberculosis

---

3. Write a short note on common human diseases caused by microorganisms.

Human discases	Caustive microorganisms	Mode of transmission	Symptoms	Preventive measures / Treatment
Tuberculosis	Mycobacterium Tuberculosis (Bacteria)	Through air and sputum of infected person	Persistent cough, blood mucus, loss of weight, breathlessness	BCG Vaccine
Cholera	Vibrio cholera (Bacteria)	By flies and contaminated food and water	Watery diarrhea, vomiting, rapid dehydration.	Anticholera vaccine, maintaining personal hygene.

Human discases	Caustive microorganisms	Mode of transmission	Symptoms	Preventive measures / Treatment
Common cold	Influenza (virus)	Through air	Running nose, sneezing	Isolation of patient
Rabies	Rhabdo viridae (virus)	Animal bite	Fever, hallucination, paralysis, inability to swallow.	Anti rabies vaccine
Amoebic dysentery	Entamoba histrolytica (Protozoa)	Food, water and flies	Severe diarrhea and blood in stool	Proper sanitation to be followed and metronidazole antibiotic to be administered
Malaria	Plassmodium (Protozoa)	Female anopheles mosquito	Nausea, womiting, high fever	Antimalarial drugs like quinine and chloroquine to be taken and usage of mosquito repdients and nets.

4. How can we improve the beneficial bacterial count in human beings?

We can improve the beneficial bacterial count in human beings by adopting the following methods:

- Intake of fibre rich foods.
- Intake of seasonal fruits and vegetables.
- Intake of plenty of fermented foods with live microbes. Eat more of prebiotic foods.
- Intake of whole grains.
- Prefer plant based diet.
- Avoid artificial sweeteners.

5. Write a short note on probiotics.

- Probiotics are live food supplements used in yoghurt and other fermented milk products.
- Example: Lactobacillus acidophilus and Bifidobacterium bifidum.
- These bacteria improve the microbial spectrum in the gut and thus contribute to the following effects:
- Decrease the risk of colon cancer
- Decrease cholesterol absorption
- Prevent diarrheal diseases by increasing the immunity power.

UNIT 23

LIBRE OFFICE CALC

Learning Objectives

After the completion of this lesson, students will be able to:

- know how to create a spreadsheet through the Libre Office software.
- explore their creative thinking.
- learn how to use the functions.
- learn how to create charts.

6D4FA

EXERCISE

Page No: 281

I. CHOOSE THE BEST ANSWER

1. All functions begins with an _____ sign

a) = b) - c) > d) } **[a) =]**

2. _____ function is used to calculate the total of a given set of values.

a) Average b) Sum c) Min d) Max **[b) Sum]**

3. The _____ character is used in text formula.

a) Ampersand b) Comma c) Exclamation d) Hyperlink

[a) Ampersand]

4. Which of the following is a relational operator?

a) + b) > c) - d) NOT **[b) >]**

5. The _____ function returns the smallest value in a set of values.

a) Average b) Sum c) Min d) Max **[c) Min]**

II. ANSWER IN DETAIL

1. Explain count function with an example.

- Count function is used to Counts the number of values from the given set of values.
- Example = COUNT(A2:A6)
- Result is 5.

---

2. What is the purpose of charts?

- The purpose of chart is to visualize the data for easy understanding.

---

3. What is the use of Sorting?

- Sorting is used to arranging a given set of data according to a particular order (ascending or descending)

---

4. What is the use of MAX () and MIN () functions?

MAX() :

- It calculates the maximum value from a given set of values.

MIN() :

- It calculates the minimum value from a given set of values.

---

5. What is cell address?

- The cell address is a combination of column letter and row number. The first active cell's address will be A1.

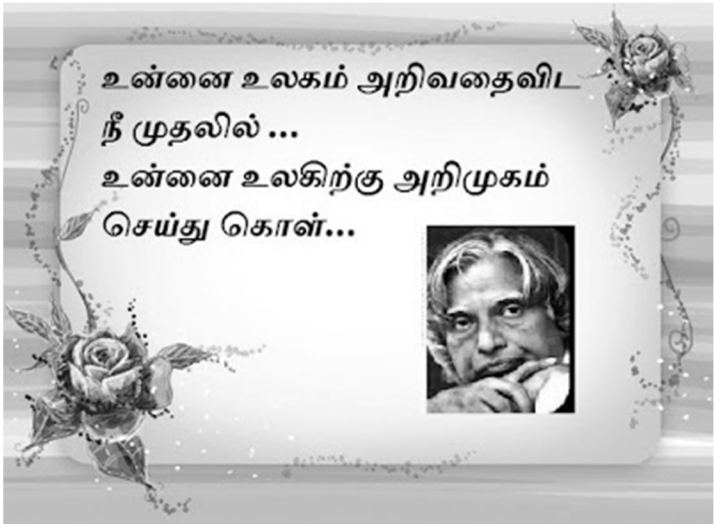

VIRUDHUNAGAR DISTRICT

Annual Examination - 2024

Time : 2.30 Hours **Marks : 100**

I. Choose the best answer : **12x1=12**

1) S.I. Unit of temperature is _____

a) celsius b) fahrenheit c) Kelvin d) ampere

2) If the Image and object distance is same, then the object is placed at

a) infinity b) at F c) between F and P d) at C

3) When an abonite rod is rubbed with fur, the charge acquired by the fur is

a) negative b) positive

c) partly positive and partly negative d) None of these

4) MRI stands for _____

a) Magnetic Resonance Imaging b) Magnetic Running Image

c) Magnetic Radio Imaging d) Magnetic Radar Imaging

5) Symbol of mercury is

a) Ag b) Hg c) Au d) Pb

6) Which of the following is known as azote?

a) Oxygen b) Nitrogen c) Sulpher d) Carbon dioxide

7) Solubility of carbon dioxide in water is high when the

a) pressure is low b) pressure is high

c) temperature is high d) None of the above

8) The unit of calorific value of fuel _____

a) $KJMol^{-1}$ b) KJg^{-1} c) $KJ\ kg^{-1}$ d) JKg^{-1}

9) _____ shows both living and nonliving characteristics

a) Protozoa b) virus c) Bacteria d) Fung

10) Penicillin is an antibiotic which is extracted from

a) algae b) fungi c) bryophytes d) pterido phytes

11) Cockroach moves with the help of its

a) leg b) bone c) muscular foot d) whole body

12) Wildlife protection Act was implemented in _____

a) 1986 b) 1972 c) 1973 d) 1971

II. Fill in the blanks : 5x1=5

13) A simple barometer was first constructed by _____

14) Dry ice is used as a _____

15) The boiling point of water is _____

16) The largest cell is egg of an _____

17) _____ seeds transfer their unique characteristics.

III. State True or False. If False correct it : 5 x 1 = 5

18) Chandrayaan - 1 was launched sriharikota.

19) Acids are corrosive in nature.

20) The density of water will not change at all temperature?

21) Cardiac muscle is a voluntary muscle.

22) Female anopheles mosquito is a carrier of dengue virus.

IV. Match the following : 5 x 1 = 5

23)	Edward Jenner	-	Glucose
24)	Rhodophyceae	-	Neem leaves
25)	Carbohydrates	-	Red algae
26)	Bio-repellants	-	Gujarat
27)	Gir National Park	-	Vaccine

V. Answer any 10 of the following : 10 x 2 = 20

28) What is electric current?

29) Name three types of heat transfer

30) What is an ultrasonic sound?

31) Define magnetic field

32) Write the symbols for the following elements.

a) Oxygen b) Gold c) Calcium d) Cadmium

33) Write the names of the following compounds

a) CO b) N_2O c) NO_2 d) PCl_5

34) Define : Specific heat capacity.

35) Expand CNG. List out its uses.

36) Write the four types of bacteria based on their shape

37) Mention the function of 'Alveoli'?

38) How is the skeleton of a bird well suited for flying?

39) Name the methods of sowing?

40) Name the two endangered animals.

VI. Answer any 8 of the following : **8 x 4 = 32**

41) Give the different types of friction and explain each with an example.

42) i) State snell's law of refraction

ii) Define the refractive index of a medium

43) Explain series and parallel circuit

44) Mention the uses of the following compounds.

a) Baking soda b) Bleaching Powder c) Quick lime

45) Write the chemical formula for the following compounds.

a) Aluminium sulphate

b) Silver nitrate

c) Magnesium Oxide

d) Barium chloride

46) What are the uses of acids & bases?

47) Write difference between Monocot and dicot plants?

48) Draw the structure of human eye and label its.

49) What are the effects of acid rain? How can prevent them?

50) What are the physical changes that occur in boys and girls during adolescence?

VII. Answer in detail : **3 x 7 = 21**

51) Write a note on Apollo missions.

(OR)

List out the uses of magnets.

52) Write the skeleton equation for the following word equation and then balance them.

a) Carbon + Oxygen → Carbon dioxide

b) Phosphorus + Chlorine → Phosphorus pentachloride

c) Sulphur + Oxygen → Sulphur dioxide

d) Magnesium + hydrogen chloride → Magnesium chloride + Hydrogen

(OR)

How is water purified at a water purification plant?

53) Name the different types of joints. Give one example for each

(OR)

Write a note on Blue Cross.

VIRUDHUNAGAR DISTRICT

Annual Examination - 2023

Time : 2.30 Hours **Marks : 100**

I. Choose the best answer: **12x1=12**

1. SI unit of temperature is _____.

a) Celsius b) Fahrenheit c) Kelvin d) Ampere

2. If the image and object distance is same, then the object is placed at

a) infinity b) at F c) between F and 2 F d) at C

3. Sound waves travel very fast in

a) air b) metals c) vacuum d) liquids

4. _____ is called as Red planet.

a) Mercury b) Venus c) Earth d) Mars

டால்பின் பப்ளிகேசன்ஸ் புத்தகங்கள் கிடைக்குமிடங்கள்

சென்னை	M.K. ஸ்டோர்ஸ் - 044-25386143, F.A. ஸ்டோர்ஸ் - 97105-68240, M.R. ஸ்டோர்ஸ் - 91766-64596, அராபா புக் டிரேடர் - 044-25987868, கிங்ஸ் புக் ஹவுஸ் - 044-25367660, பிஸ்மி புக் சென்டர் - 044-25380666, லிம்ரா புக் சென்டர் - 99400-39953, பிரின்ஸ் புக் ஹவுஸ் - 044-42053926, நூர் புக் சென்டர் - 81487-23350, பழனிராஜ் - 98414-94023, தாம்பரம் : ஸ்ரீராம் அன் கோ - 044-22266431, ரெட்ஹில்ஸ் : திருமலை புக் சென்டர் - 98411-53261
மதுரை	மனோ புக் சென்டர் - 0452-2621577, ஜெயம் புக் சென்டர் - 0452-2623636, வெற்றி புக் சென்டர் - 98434-61624, M.P.S.S. புக் ஷாப் - 80981-51515, சன்மதி டிரேடர்ஸ் - 97872 61333, மீனாட்சி புக் - 94432 62763, M.V. சதீஸ்குமார் - 98433-49892
கோவை	மெஜெஸ்டிக் புக் ஹவுஸ் - 99943 43334, கண்ணன் புத்தக நிலையம் - 95858 88890, சேரன் புக் ஷாப் - 0422-2396623, முருகன் புக் டிப்போ - 93611-11510, பொள்ளாச்சி ; கலைமகள் ஸ்டோர்ஸ் - 04259-228738, அமிர்தம் பேப்பர் மார்ட் - 98651-03333, அன்னூர் - ஸ்ரீ கார்த்திகேயா ஸ்டோர்ஸ் - 94436 52226
திருச்சி	ராசி பப்ளிகேசன்ஸ் - 0431-2703692, சுமதி பப்ளிகேசன்ஸ் - 0431-2703230, ஸ்ரீ முருகன் புக்சென்டர் - 0431-2703076, காயத்ரி புக் ஹவுஸ் - 97517-87873, ஸ்ரீராகவேந்திரா ஸ்டோர்ஸ் - 97887-57427, துறையூர் : கே.கே.ஆர் ஸ்டோர்ஸ் - 98656-58650
விழுப்புரம்	சபரிநாதன் பிரதர்ஸ் - 04146-222581, புக் பார்க் - 99944-45135
கள்ளக்குறிச்சி	கிருபா ஸ்டேசனரி - 04151-223114,
சேலம்	விக்னேஷ் புக் சென்டர் - 0427-4020409, S.V.S புக் ஷாப் - 98659-06262
கடலூர்	பெல் புத்தக நிலையம் - 04142-652252
சிதம்பரம்	வெற்றி புக் சென்டர் - 94432-22648, ஜெயம் புக் சென்டர் - 93630-60516
தஞ்சாவூர்	ஸ்ரீனிவாசா புக் சென்டர் - 94865-25806, முருகன் பப்ளிகேசன்ஸ் - 96779-99905, கும்பகோணம் : ஸ்ரீ மார்கண்டேயா புக் டிப்போ - 0435-2420750, ஒரத்தநாடு: செல்வ விநாயகா பேப்பர், - 99435-57292, R.S.V புக் சென்டர் - 9942968475
திருவண்ணாமலை	பிச்சாண்டி முதலியார் - 94432 14725, K. உதயகுமார் - 94874-09687
வேலூர்	பூமிநாதன் - 93451 72090, வேலூர் புக் சென்டர் - 04162-213250, திருப்பத்தூர் (வேலூர்) : ரவிக்குமார் - 97863 15453
ஈரோடு	செந்தில் புக் பேலஸ் - 04242-214886, தனா புக் கம்பெனி - 99943-71123, செல்வம் புக் சென்டர் - 98431-99697, பள்ளிப்பாளையம் : அம்மன் சஞ்சீவி புக் சென்டர் - 97860-40230, பவானி : தனா புக் சென்டர் - 94862-30921, கோபி : கிராவிட்டி புக் சென்டர்-9385728528
திருவாரூர்	வி. ராமச்சந்திரன் - 94866-86627
ராமநாதபுரம்	ராமநாதசுவாமி புக் ஷாப் - 94434-91772, அருணா நோட் புக் சென்டர் - 98425-37005
சிவகங்கை	நியூ அய்யனார் புக் ஷாப் - 9994079013, காரைக்குடி : ஞானம் புக் சென்டர் 9789886575
கிருஷ்ணகிரி	ஸ்ரீ ரமணா புக் ஹவுஸ் - 90253 13661
திருநெல்வேலி	ஷியாமளா புக் ஷாப் - 94872-44633, சித்ராதேவி புக் சென்டர் - 76676-64293, ஸ்ரீகிருஷ்ணா புக்ஸ் - 98945-55484
திண்டுக்கல்	அய்யனார் புக் சென்டர் - 95008-62024, பழனி : தர்சன் புக் எம்போரியம் - 8667218504
திருப்பூர்	மகேஸ்வரி புக் ஸ்டால் - 94420-04254, சூர்யா பேப்பர் ஸ்டோர்ஸ் - 9994710201
தேனி	மாயா புக்ஸ் & கிப்ட்ஸ் - 94439-29273, K. சுப்பராஜ் - 88703-16922
நாமக்கல்	ஸ்ரீ கணபதி புக் சென்டர் - 70948-07585, திருச்செங்கோடு: சோழா புக் ஹவுஸ்- 9842753949
தர்மபுரி	ஸ்ரீ கிருஷ்ணா ஸ்கூல் நீட்ஸ் 9150070034
தூத்துக்குடி	ஸ்ரீ துர்கா ஸ்டோர்ஸ் - 96003-33452, ஈகிள் புக் சென்டர் - 9486688333
புளியங்குடி	ஸ்டுடண்ட் புக் சென்டர் - 79046-69191
விருதுநகர்	சேது புக் சென்டர் - 94864-61400, அருப்புக்கோட்டை : பாலாஜி புக் சென்டர் - 94439-13738

விடுதிக்குக் கொண்டுபோகும் நேரமில்லையா?
படுத்துக் கொண்டுபோகும்

எமது வெளியீடுகள் (STATE BOARD)

6th to 12th Std - **STEP TO SUCCESS ENGLISH**

10th to 12th Std - **ELITE ENGLISH**

6th to 12th Std - **உன்னால் முடியும் தமிழ்**

10th to 12th Std - **அமுத சுரபி தமிழ்**

6th to 10th Std - **சமூகஅறிவியல்**
(Tamil & English Medium)

8th to 10th Std - **அறிவியல்**
(Tamil & English Medium)

DOLPHIN PUBLICATIONS®

239, Keelappatti Street, Srivilliputtur - 626 125. Virudhunagar Dt. TN.

Cell : 98653 06197 / 89256 77710 / 99435 67646
93453 14146 / 93453 30937

Mail us : dolphin.pub2005@gmail.com | Visit us : www.kalvidolphin.com

94427 17794
63743 17883